Date: 26/9/

Notes And Coins

Currency

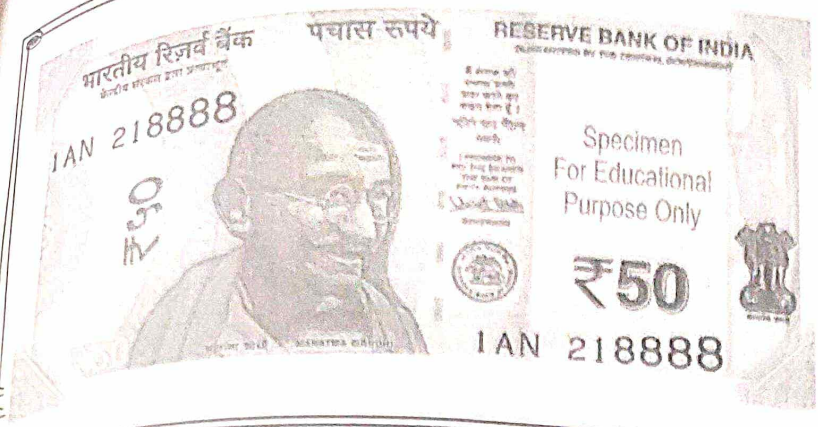

Which note is it?

- [ ] 10 rupee
- [x] 50 rupee

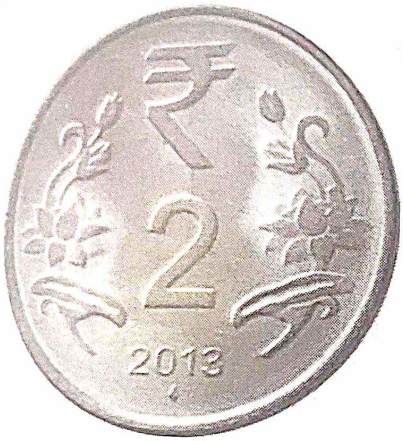

Which coin is it?

- [x] 2 rupee
- [ ] 5 rupee

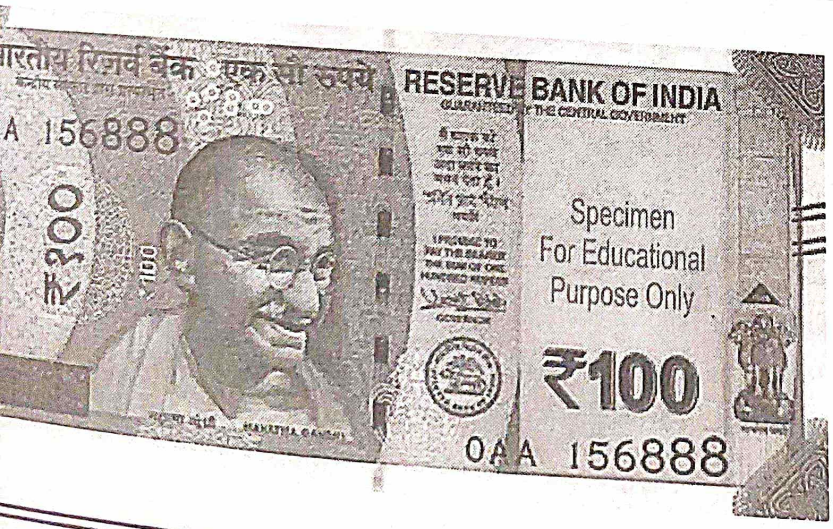

Which note is it?

- [x] 100 rupee
- [ ] 2000 rupee

Notes And Coins

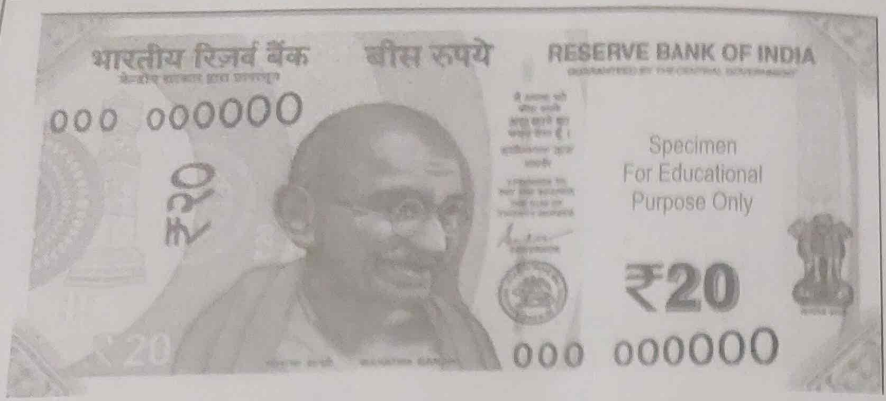

Which note is it?

- [ ] 100 rupee
- [x] 20 rupee

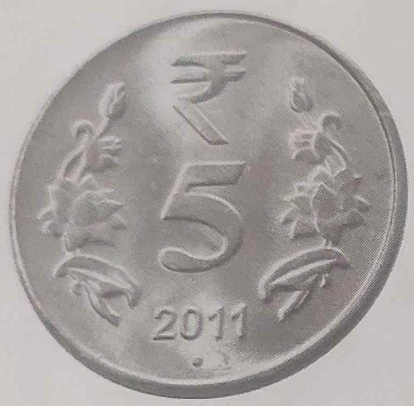

Which coin is it?

- [ ] 1 rupee
- [x] 5 rupee

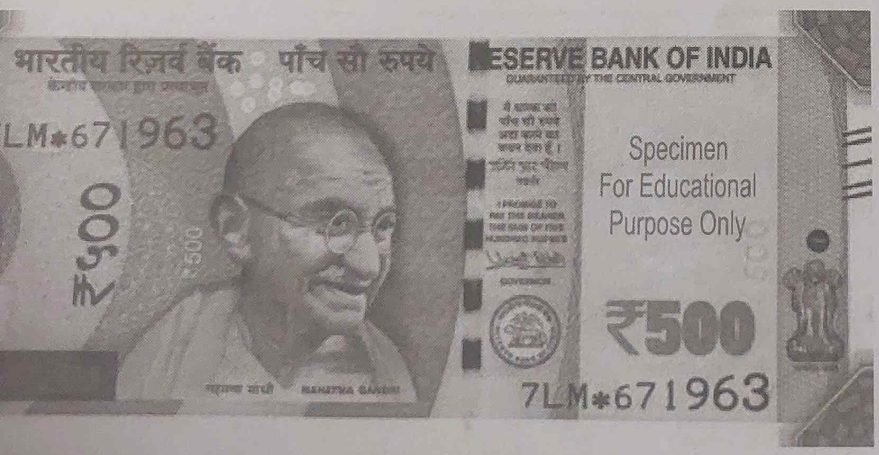

Which note is it?

- [x] 500 rupee
- [ ] 10 rupee

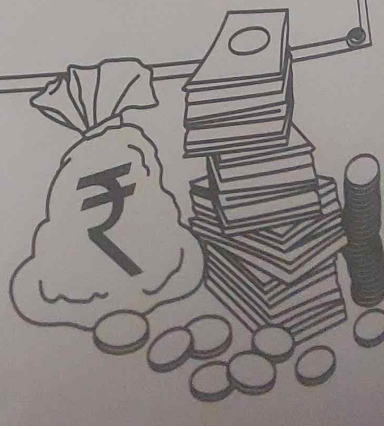

cator!

ntify the currency.

ck the correct option.