Veda International School

Kusugal Road, Hubballi

(ICSE Board)

WORKSHEET

Name: _____ **Subject: Mathematics** **Date: _____**

Roll No : _____ **Grade : III_____**

Teacher Sign : **Total Marks: 10M**

1)

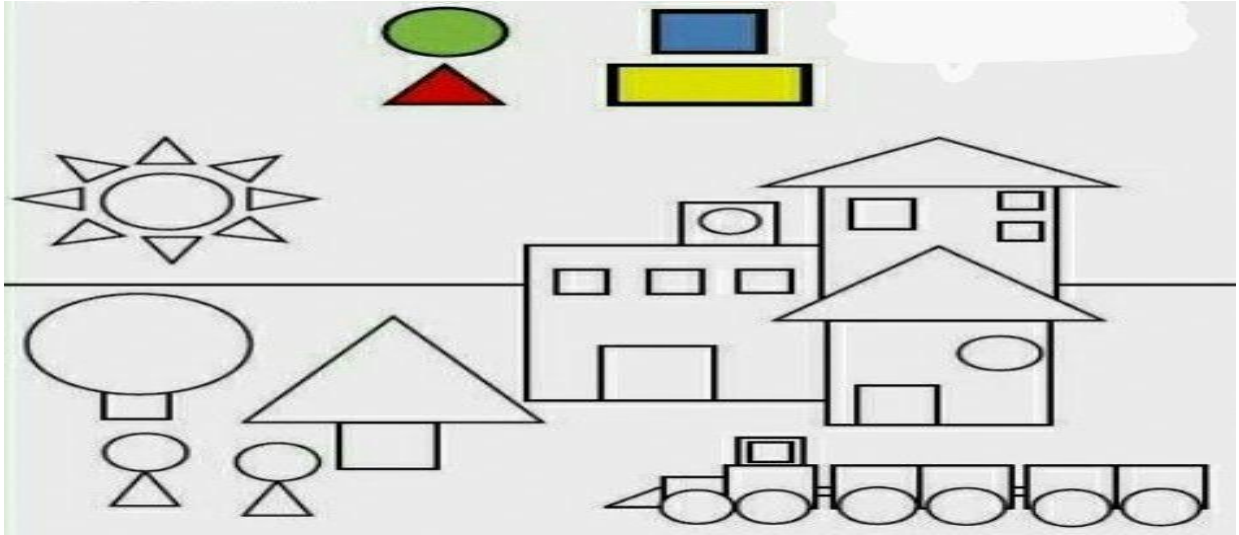

Colour according to codes given below: (3M)

2)

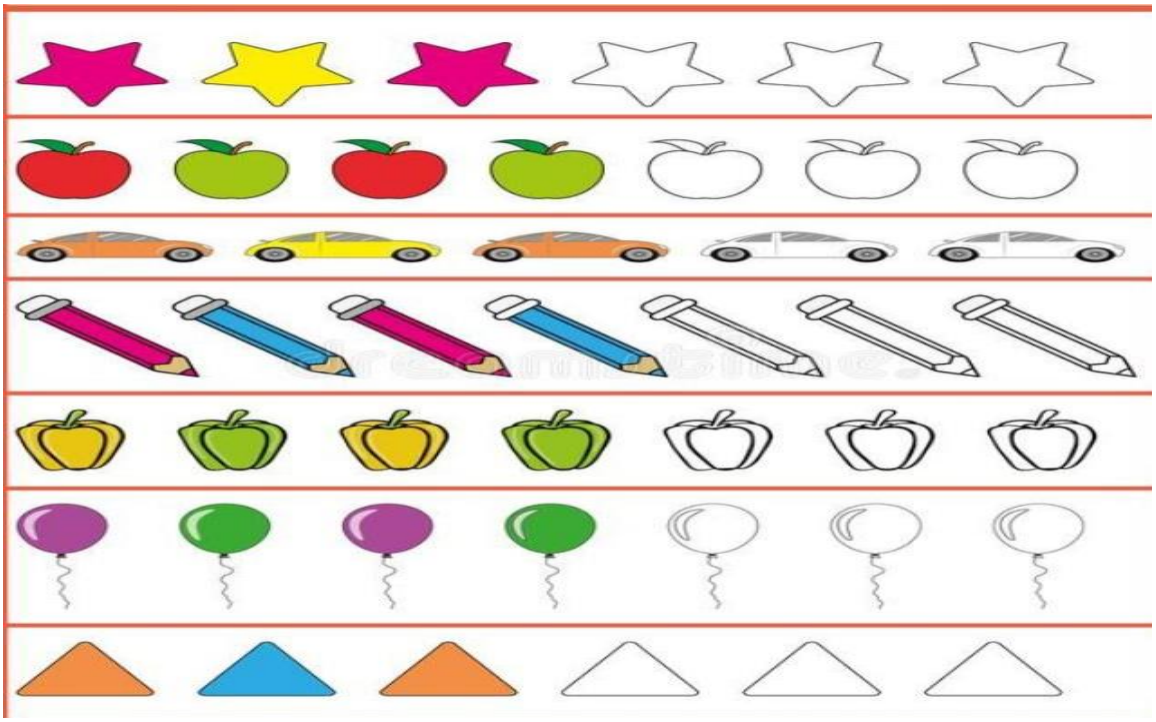

Follow the pattern and colour accordingly : (3M)

3)

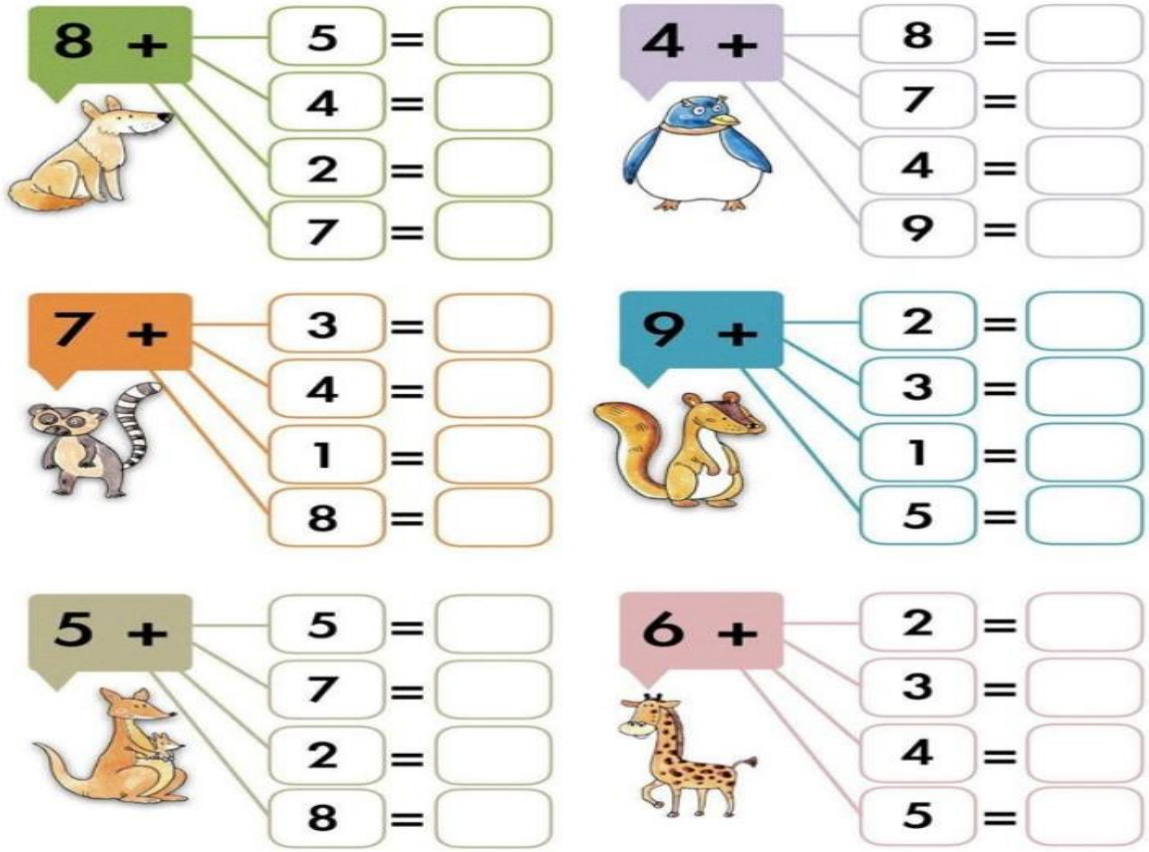

Add the following: **(2M)**

4)

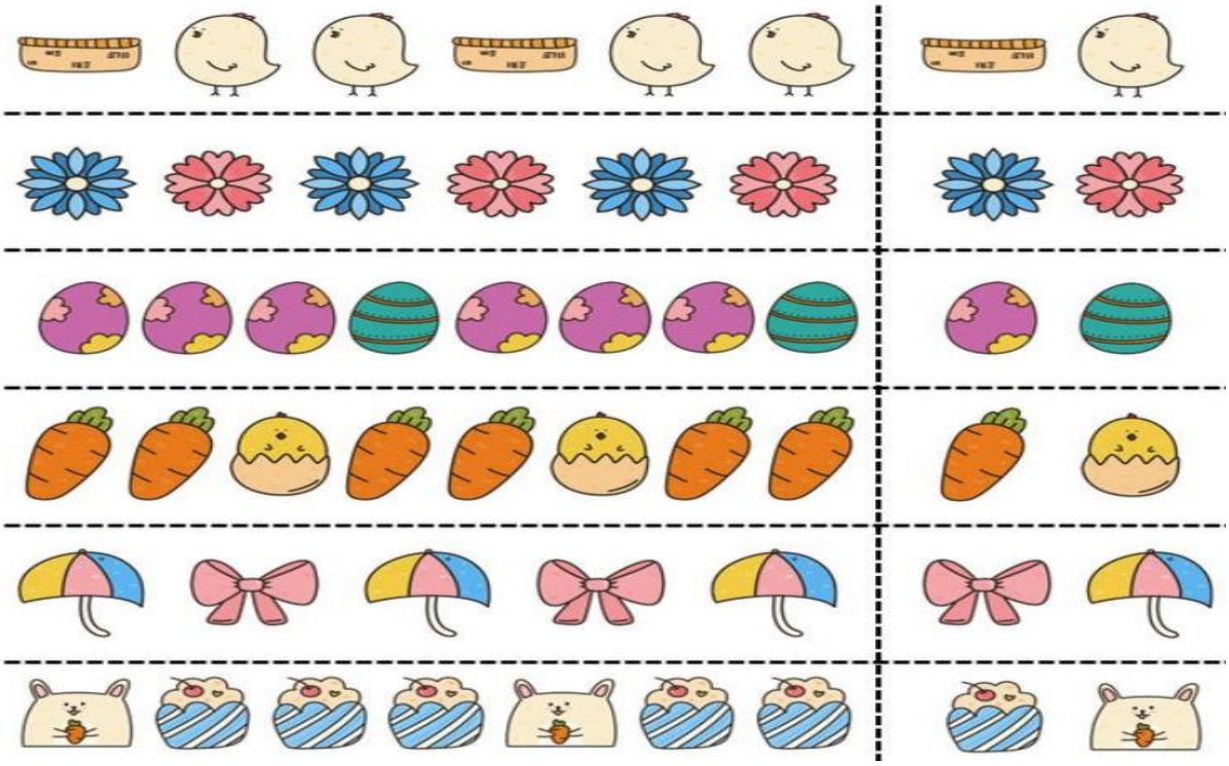

Circle the picture that comes next . **(2M)**