Veda International School

Kusugal Road, Hubballi Ph: 0836-2002275

(ICSE Board)

WORKSHEET

Name: _____ Subject: Mathematics Date: _____

Roll No : _____ Grade : V

Teacher Sign : _____ Total Marks: 10M

A. Count the sides and corners of the following shapes. (5M)

Shape	Name	Number of sides	Number of corners
	Triangle		
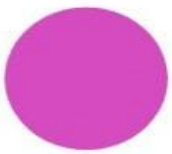	Circle		
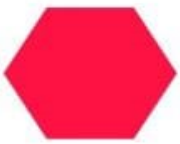	Hexagon		
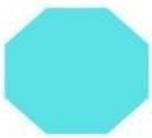	Octagon		
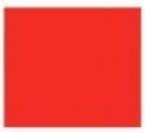	Square		

Edit with WPS Office

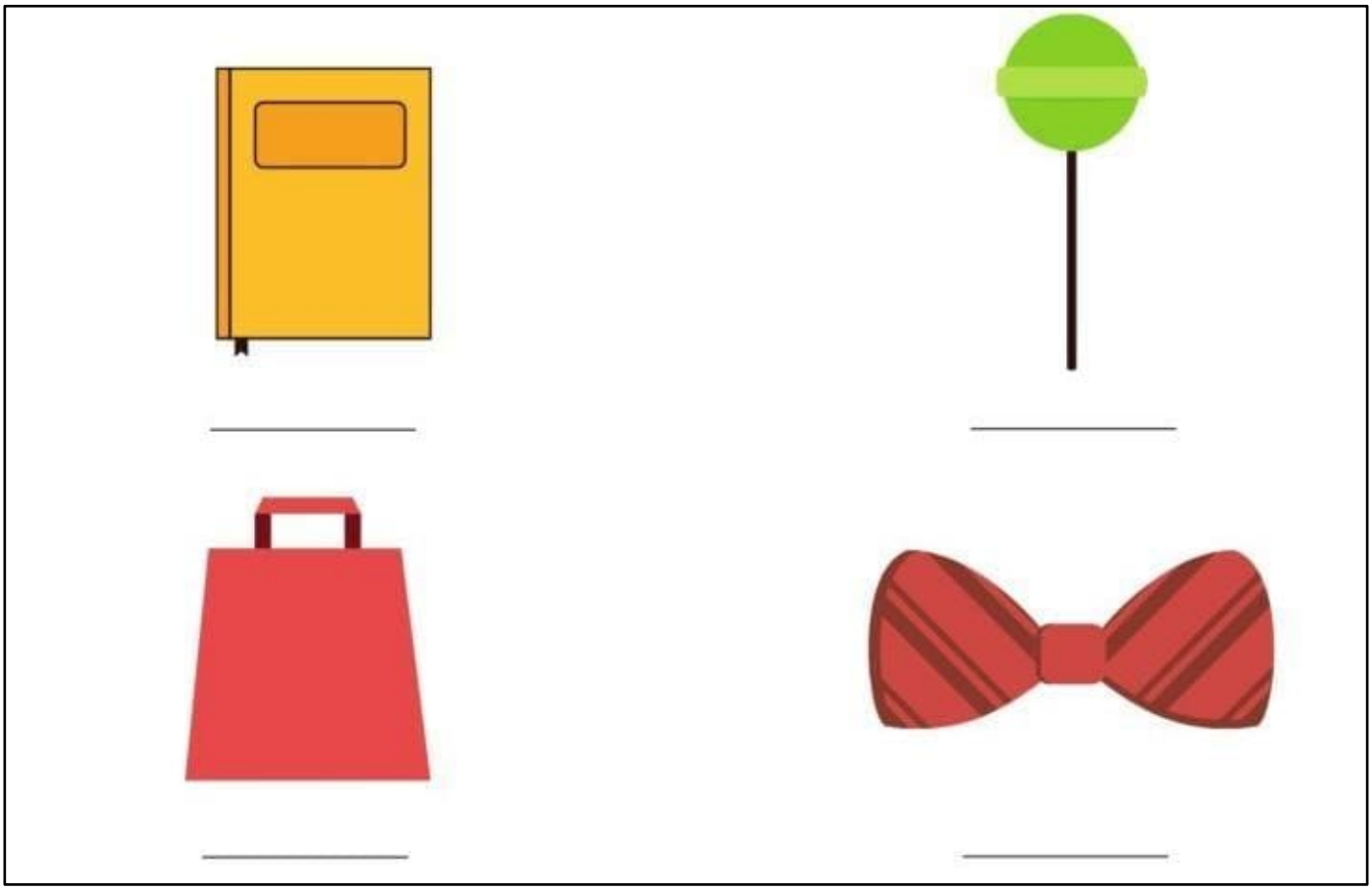

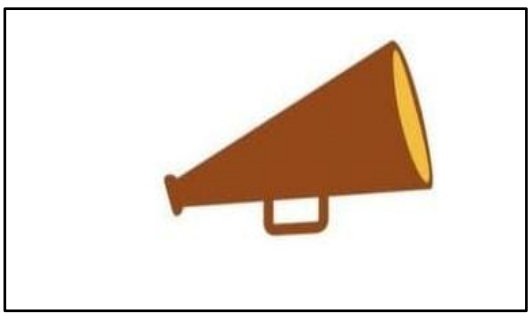

B. Look at the objects below. Are they symmetrical? Write Yes or No in the blanks.

(5M)

_____

Edit with WPS Office

Edit with WPS Office